ANIMAL SKELETONS: Can you match the animals to their skeletons

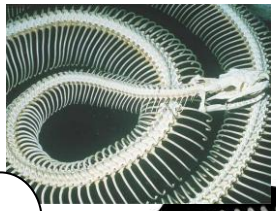

1

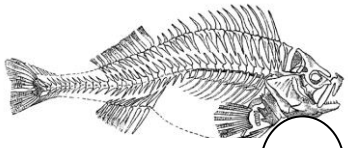

2

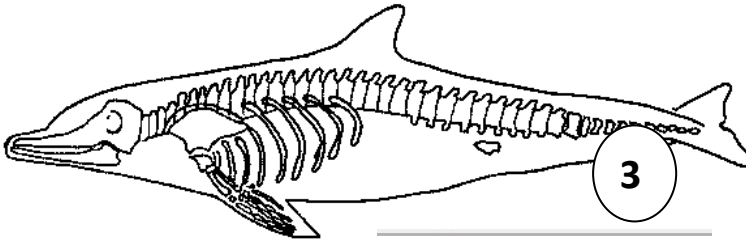

3

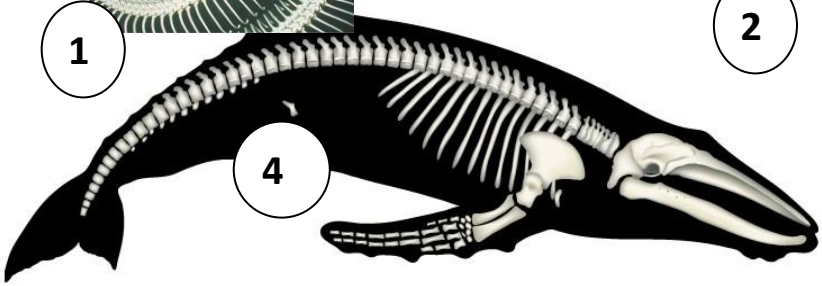

4

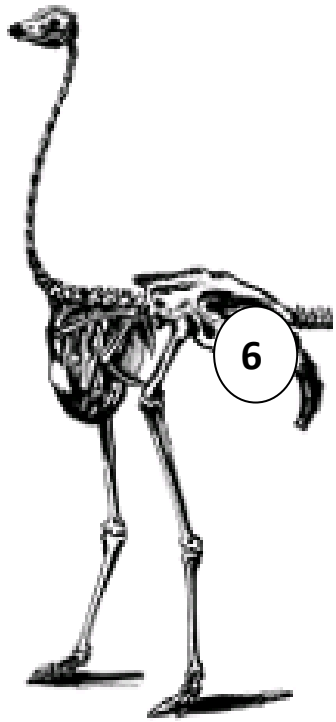

6

1. Which animal does the skeleton belong to?

a. Lion _____

b. Whale_____

c. Frog_____

d. Salamander_____

e. Penguin_____

f. Snake_____

g. Fish_____

h. Bat_____

i. Turtle _____

j. crocodile _____

k. Dolphin _____

l. rabbit _____

m. ostrich _____

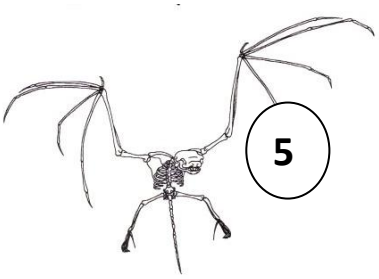

5

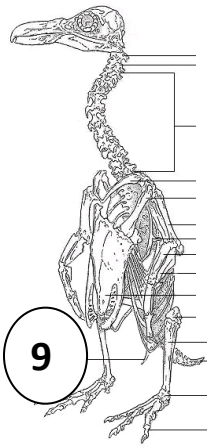

9

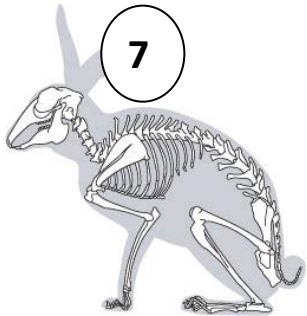

7

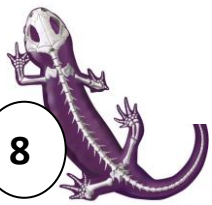

8

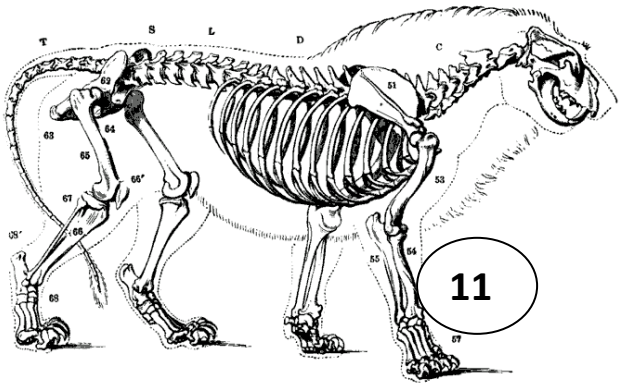

11

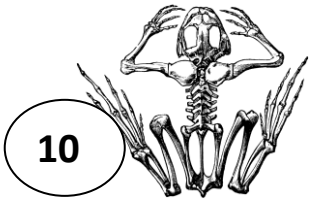

10

2. Put the animals into their animal groups.

Mammals ……

……

Fish ……

Reptiles ……

Amphibians ……

Birds ……

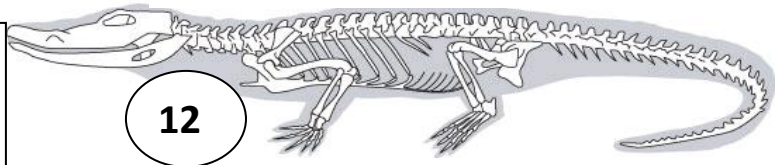

12

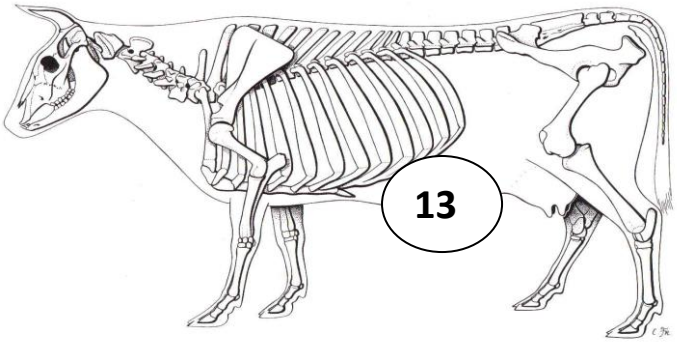

13